Geography 7.1

Oklahoma Georgraphical Features

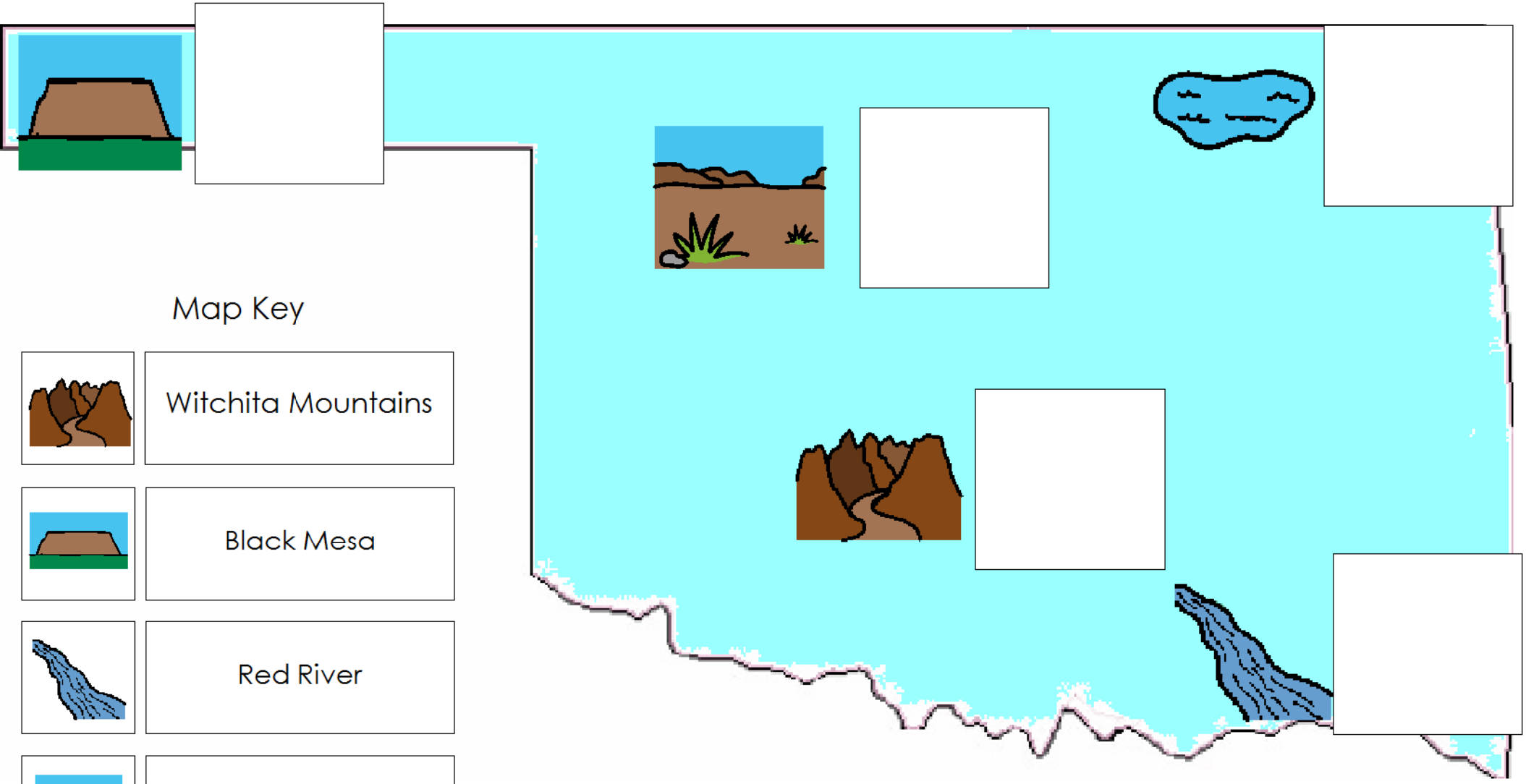

Map Key

	Witchita Mountains
	Black Mesa
	Red River
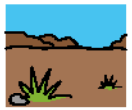	Great Plains
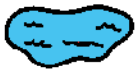	Grand Lake

Match the symbol to the real geographical feature.

plateau

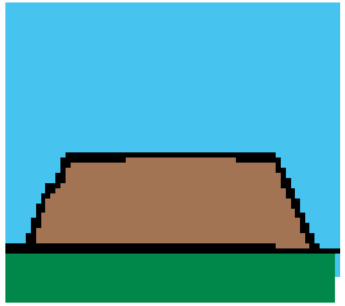

river

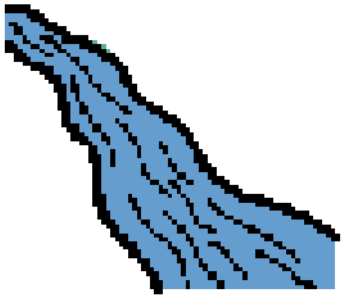

mountain

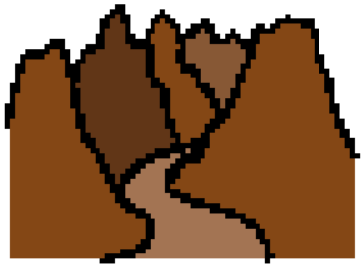

lake

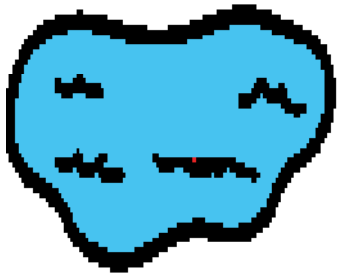

plain

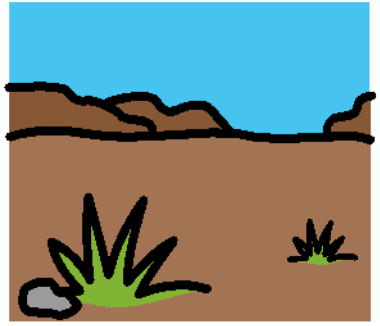

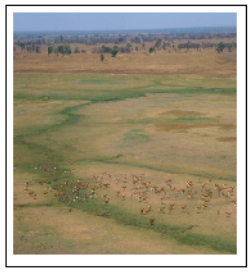
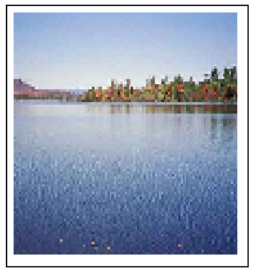
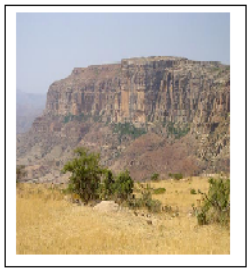
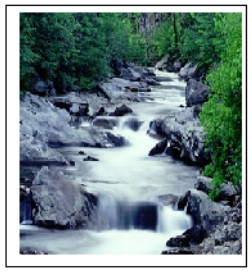
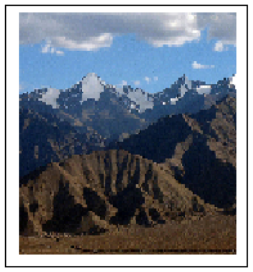

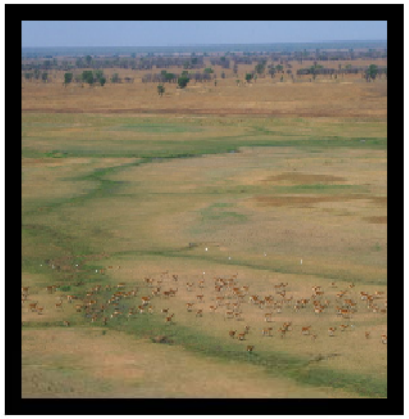
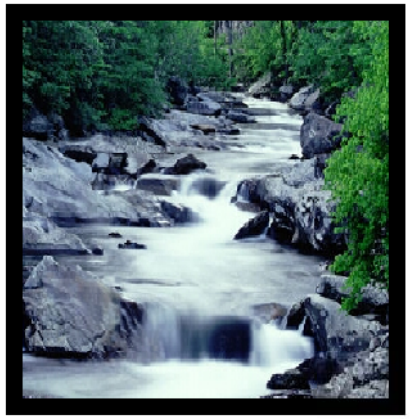
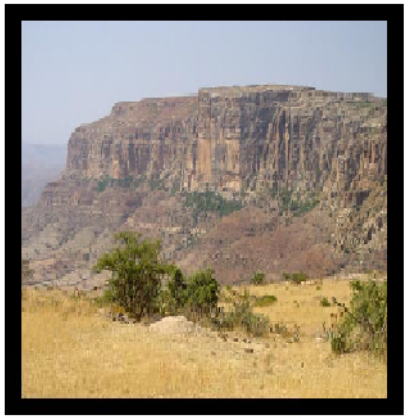
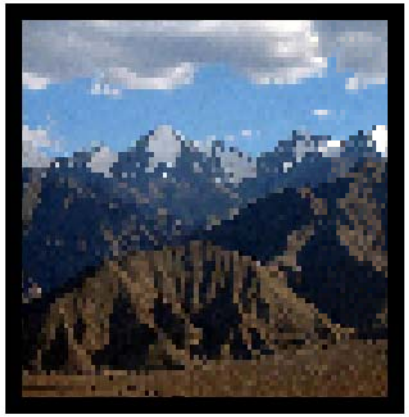
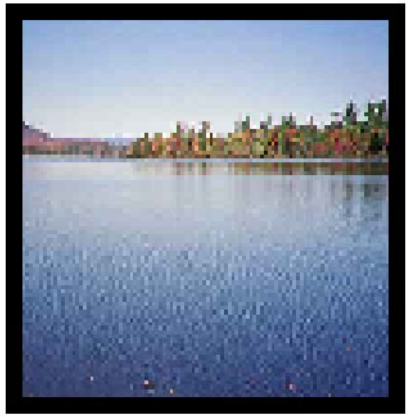

Geography 7.1
Identify the relationship between actual geographical features and their representations on maps.
Instructions:
Glue the map to the file folder.
Glue the matching worksheet to the file foler.
Laminate folder.
Cut out manipulatives and laminate.
Adhere soft velcro to the blank squares.
Adhere scratchy velcro to the picture cards.